1

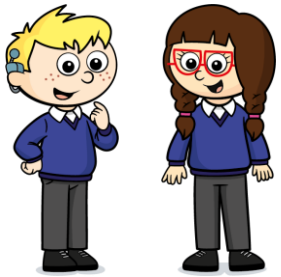

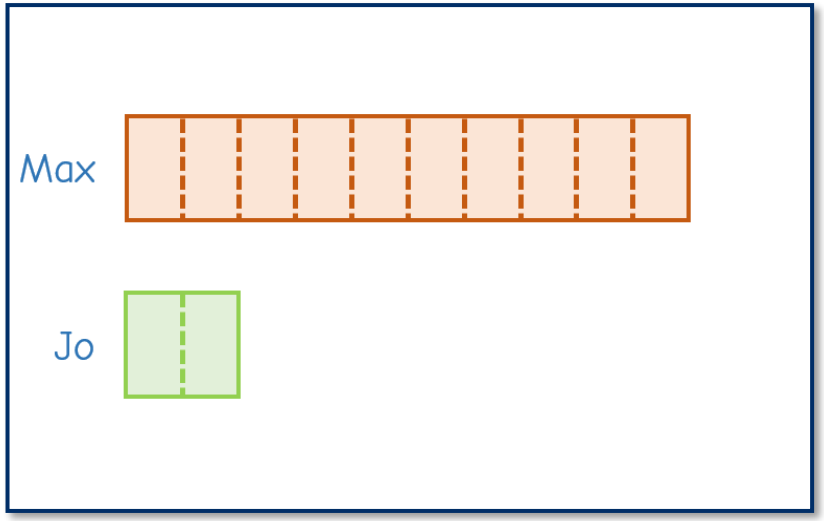

Max has 10 cards.

Jo has 2 cards.

Max gives Jo 6 cards.

How many more cards does Jo have than Max now?

2

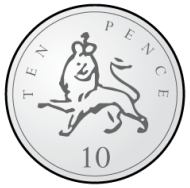

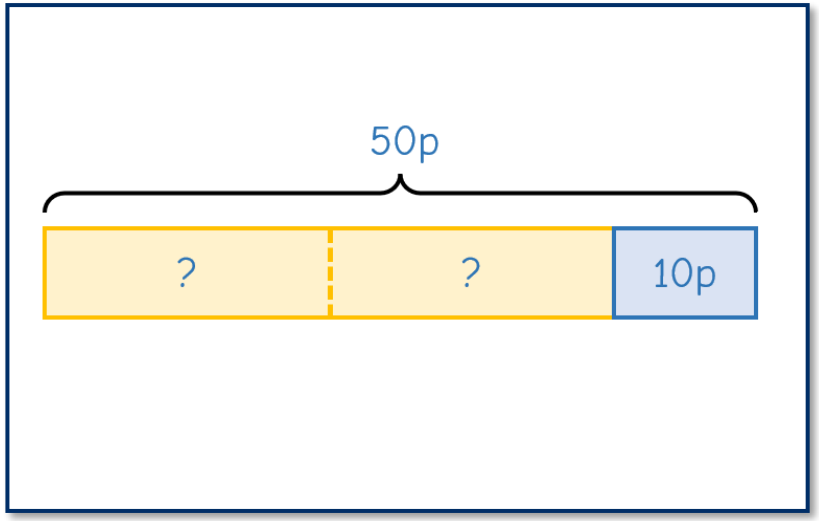

Kim buys 2 mince pies.

She pays with a 50p coin.

She gets 10p change.

How much does one mince pie cost?

3

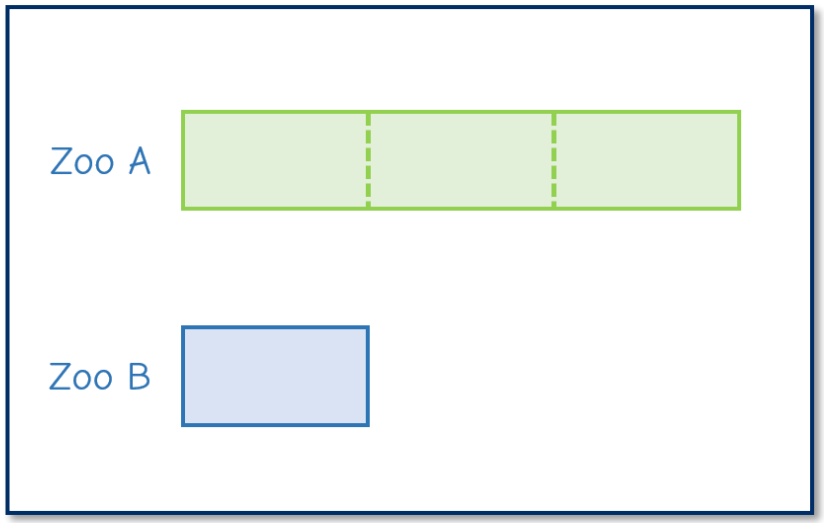

Zoo A has 3 times as many penguins as Zoo B.

- Zoo A releases $\frac{2}{3}$ of their penguins into the wild.
- Zoo A gives $\frac{1}{2}$ of their remaining penguins to Zoo B.
- Zoo A has 10 penguins left.

How many penguins does Zoo B have now?

4

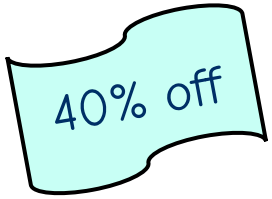

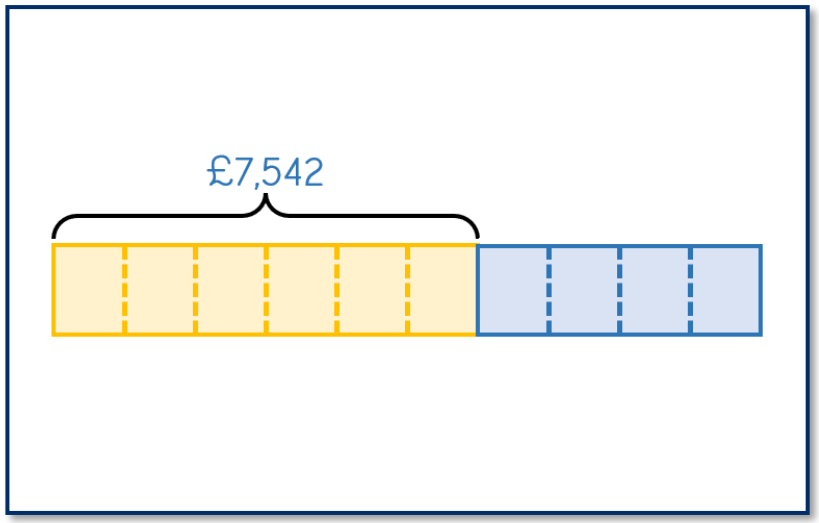

The cost of a sleigh is reduced by 40%

The cost of the sleigh is now £7,542

What was the full price of the sleigh?

The Daily Challenge

5 A baker bakes the same number of cookies, gingerbread and biscuits.

- By lunchtime, there are twice as many gingerbread as biscuits left.
- The baker sells 45 cookies.
- The number of cookies is now 17 fewer than the number of gingerbread.
- There are 323 items left.

How many of each item did the baker bake?